# Volume

## Problems

**Q1.**

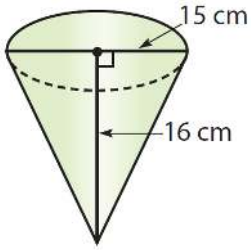

**Find the volume of the cone given below. Round your answer to the nearest tenth if necessary. Use the approximate of value of π, that is 3.14.**

**Q2.**

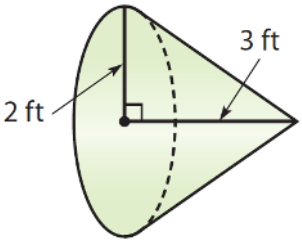

**Find the volume of the cone given below. Round your answer to the nearest tenth if necessary. Use the approximate of value of π, that is 3.14.**

**Q3.**

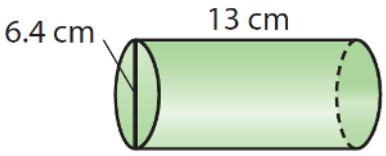

**Find the volume of the cylinder given below. Round your answer to the nearest tenth if necessary. Use the approximate of value of π, that is 3.14.**

**Q4.**

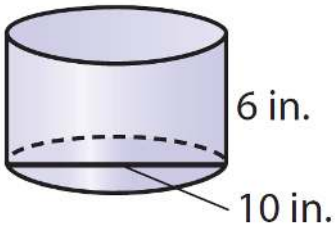

**Find the volume of the cylinder given below. Round your answer to the nearest tenth if necessary. Use the approximate of value of π, that is 3.14.**

**Q5.**

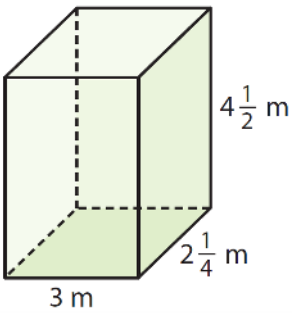

**Find the volume of the rectangular prism shown below.**