GRAPHING LINEAR EQUATIONS *ANSWERS*

Find two points and graph the line for each equation.

1.

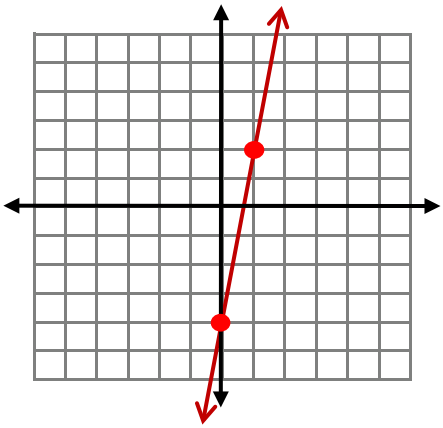

$y = 6x - 4$

2.

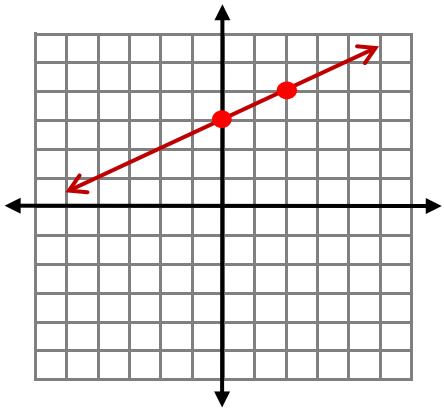

$y = \frac{1}{2}x + 3$

3.

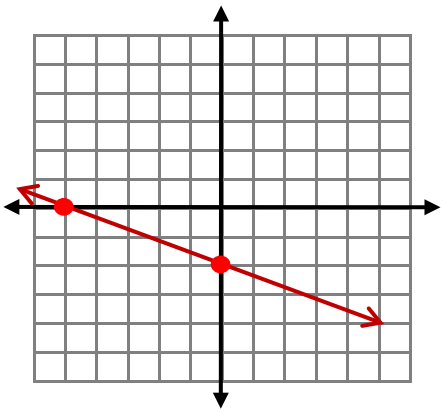

$y = -\frac{2}{5}x - 2$

4.

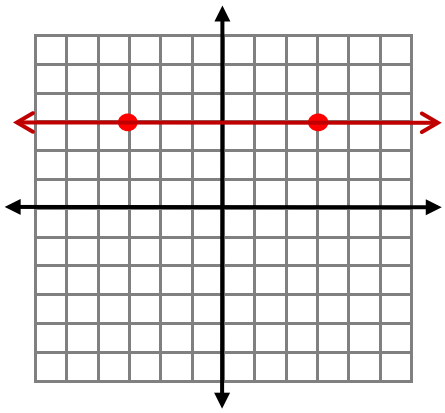

$y = 3$

5.

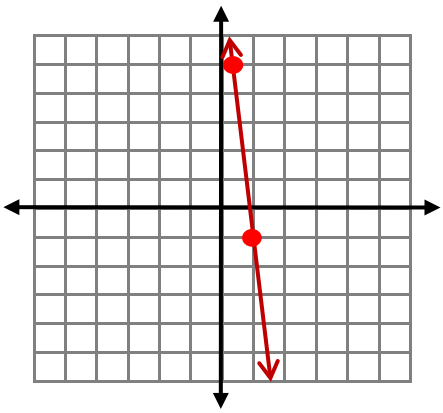

$y = -9x + 8$

6.

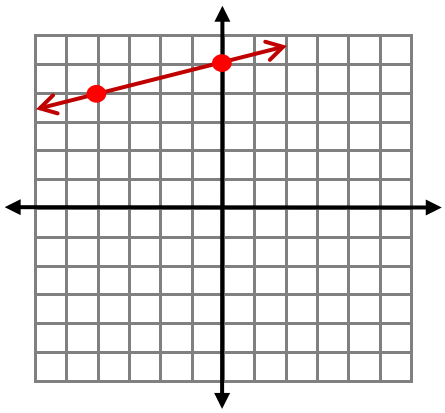

$y = \frac{1}{4}x + 5$